Numbers time

What time is it?

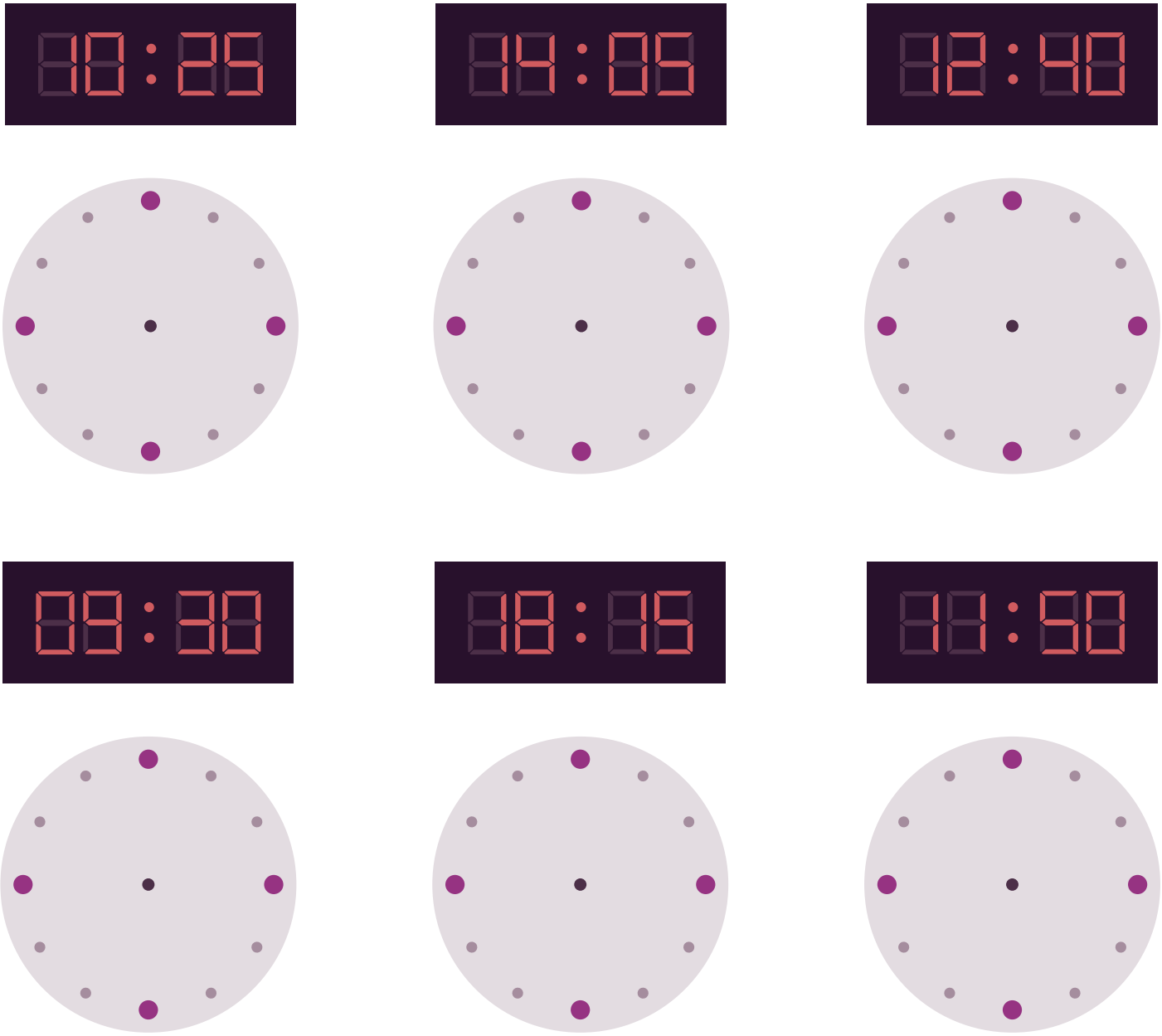

Can you draw these train times on the analogue clocks below?

Name: _____ Age: _____ City/town: _____

EMR